What time is it?

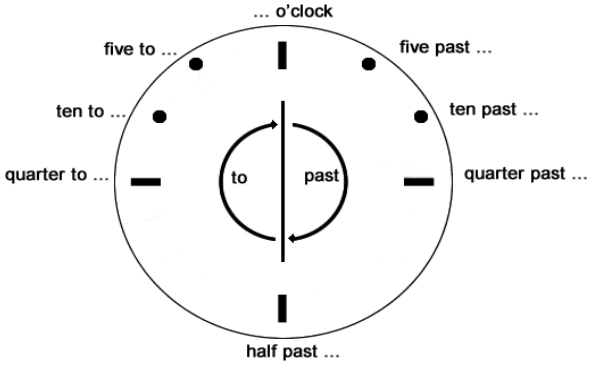

DRAW:

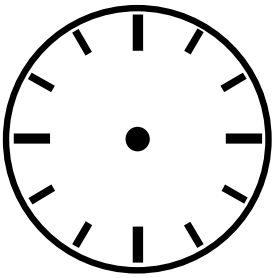

Eleven o'clock

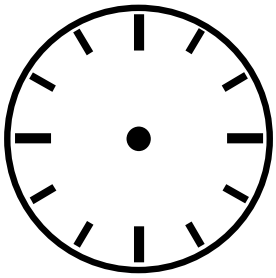

Three o'clock

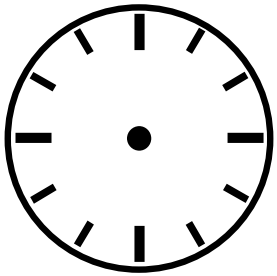

Half past three

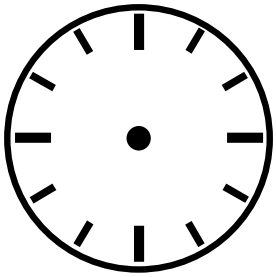

Half past twelve

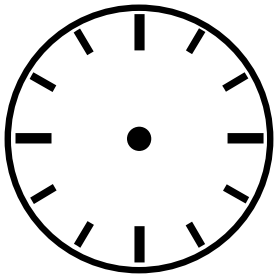

Quarter past two

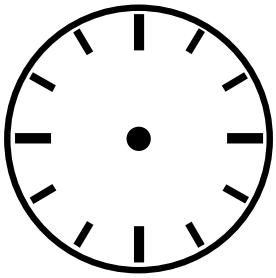

Quarter to eight

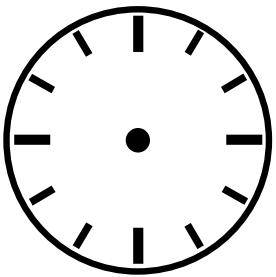

Quarter to four

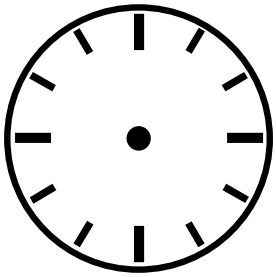

Quarter past seven

WRITE:

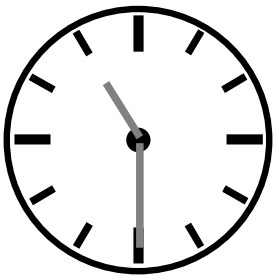

_____

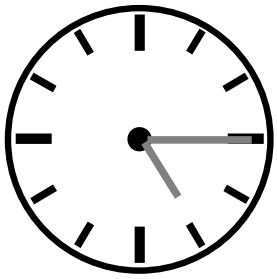

_____

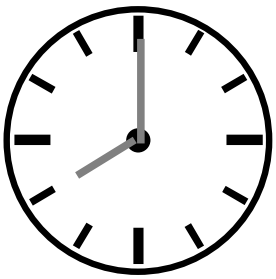

_____

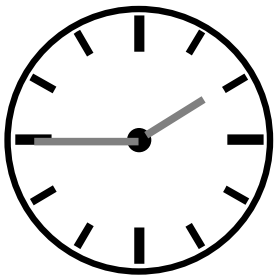

_____

2:15 _____

15:45 _____

18:30 _____

11:00 _____

7:45 _____

19:15 _____