What time is it?

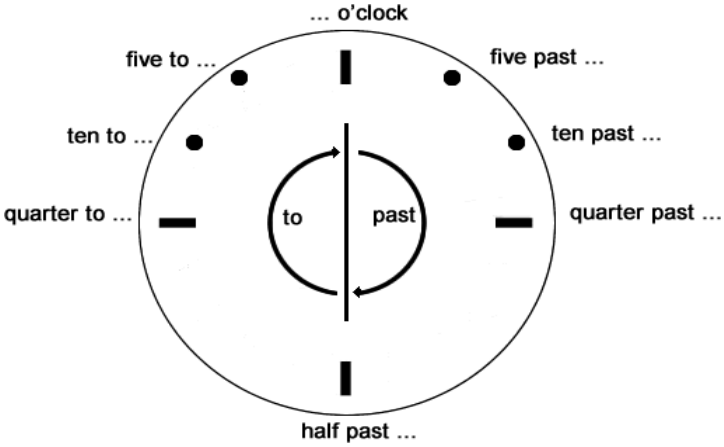

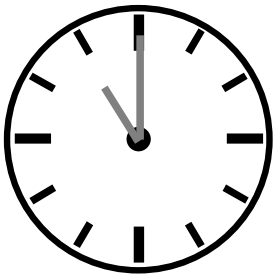
Eleven o'clock

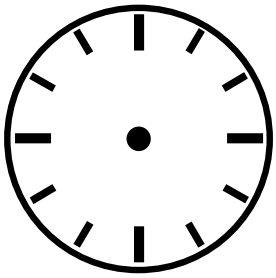
Two o'clock

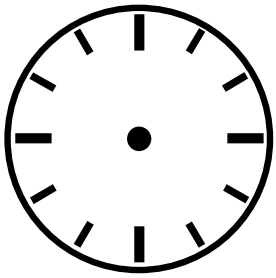
Nine o'clock

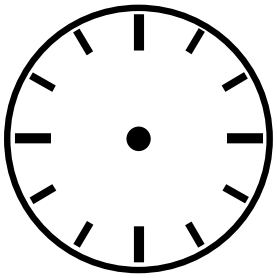
Seven o'clock

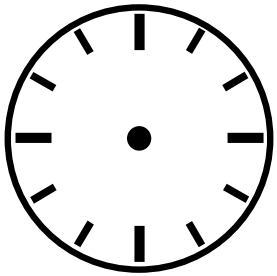
Half past six

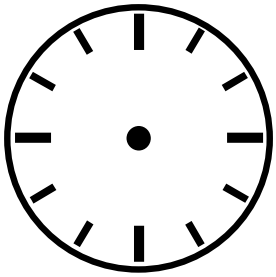
Half past twelve

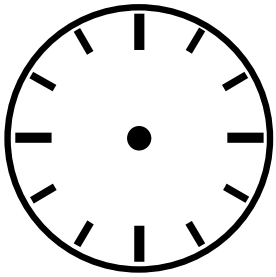
Half past three

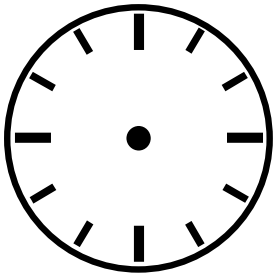
Half past ten

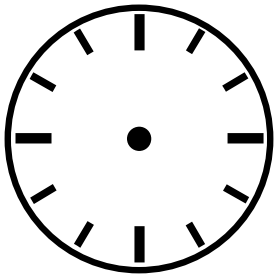
Quarter past one

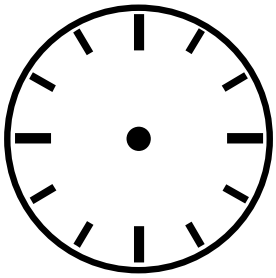
Quarter past four

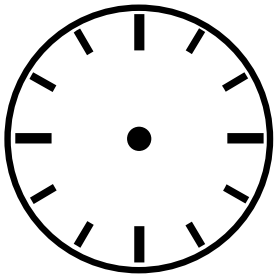
Quarter to eight

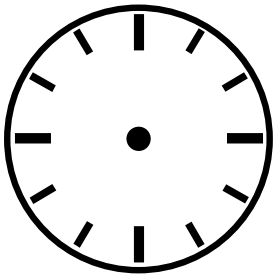
Quarter to eleven

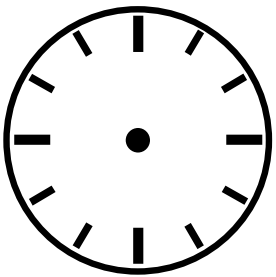
Quarter to six

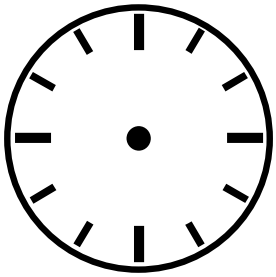
Quarter past five

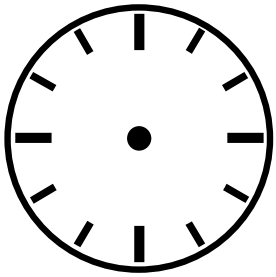
Quarter to two

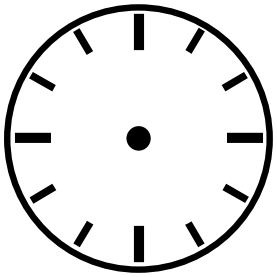
Quarter past three